Name: _____

Lunar Observations

Record the lit portion of the moon, the time of your observation, and the location of the moon. Try to predict when and where in the sky you will see what part of the moon.

Thursday, October 21	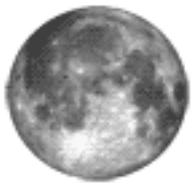
Friday, October 22	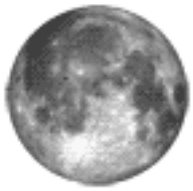
Saturday, October 23	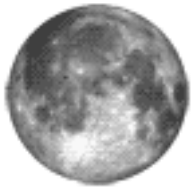
Sunday, October 24	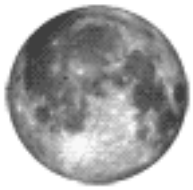
Monday, October 25	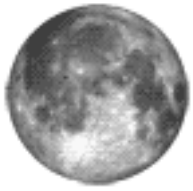
Tuesday, October 26	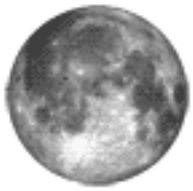
Wednesday, October 27	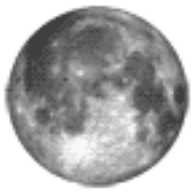

Thursday, October 28	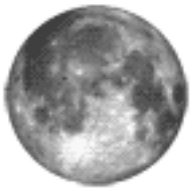
Friday, October 29	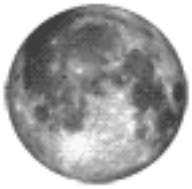
Saturday, October 30	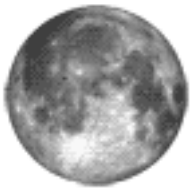
Sunday, October 31	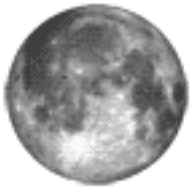
Monday, November 1	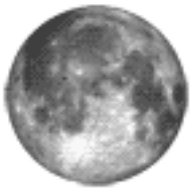
Tuesday, November 2	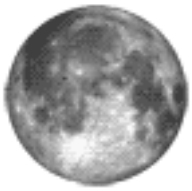
Wednesday, November 3	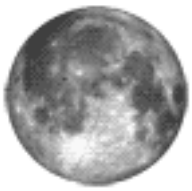

Thursday, November 4	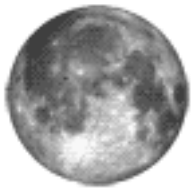
Friday, November 5	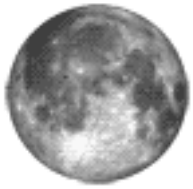
Saturday, November 6	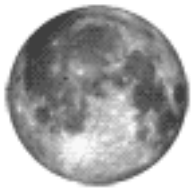
Sunday, November 7	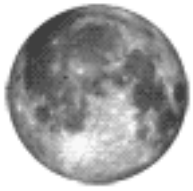
Monday, November 8	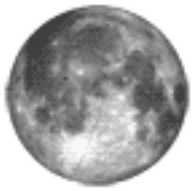
Tuesday, November 9	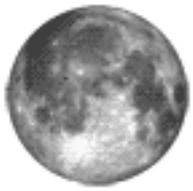
Wednesday, November 10	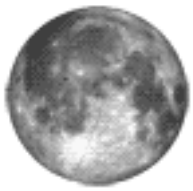

Thursday, November 11	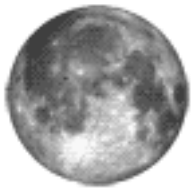
Friday, November 12	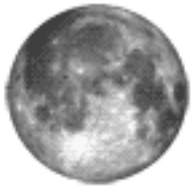
Saturday, November 13	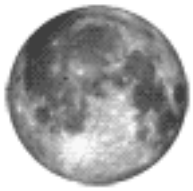
Sunday, November 14	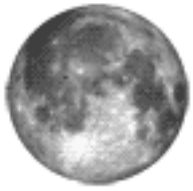
Monday, November 15	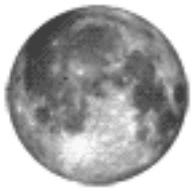
Tuesday, November 16	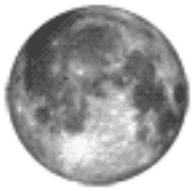
Wednesday, November 17	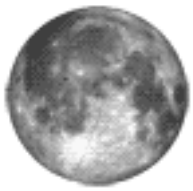